Enjoy SUMMER have fun

MAHARSHI PATANJALI VIDYA MANDIR

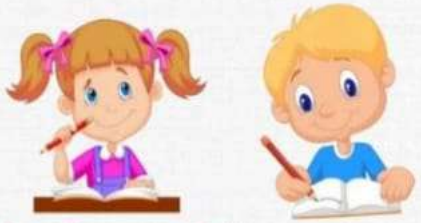

Holiday Homework

Class-4

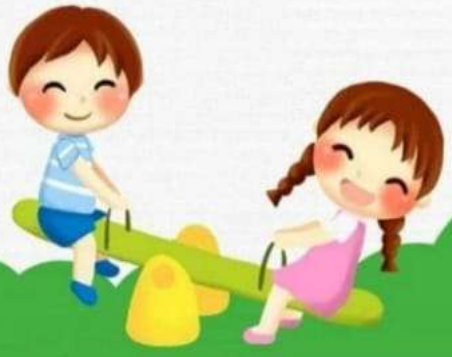

MAHARSHI PATANJALI VIDYA MANDIR

HOLIDAY HOMEWORK

CLASS-IV

SUBJECT-ENGLISH

Worksheet – 1

Write a proper nouns for the given common nouns

1. woman → _____
2. man → _____
3. mountain → _____
4. book → _____
5. movie → _____
6. monument → _____
7. holiday → _____
8. singer → _____
9. school → _____
10. country → _____

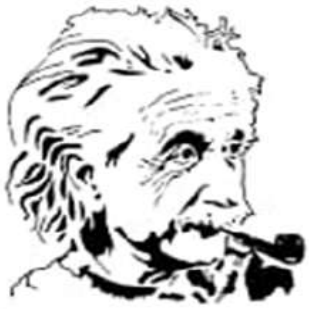

11. day → _____
12. teacher → _____
13. city → _____
14. month → _____
15. university → _____
16. restaurant → _____
17. company → _____
18. hotel → _____
19. planet → _____
20. actor → _____

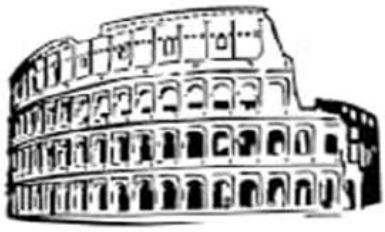

Worksheet -2

Look at the pictures and observe what each one does. Complete the sentence with the correct Being Verbs as well as a suitable form of the verb.

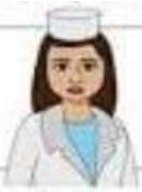

1. My mother _____ a doctor. She _____ after her patients.

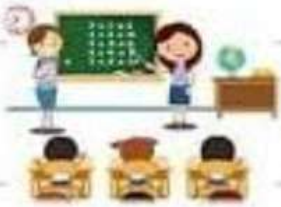

2. They_____my teachers. They _____me in my studies.

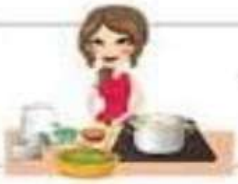

3. Sneha _____a cook. She _____tasty food.

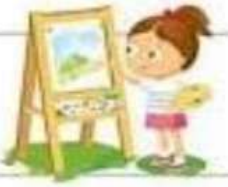

4. Sudha _____a painter. She _____very well.

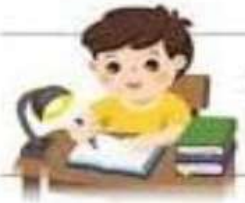

5. I _____an author. I _____written many books.

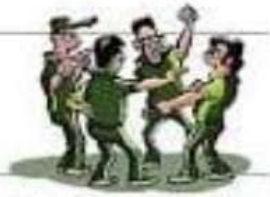

6. They all _____cricketers. They play very well.

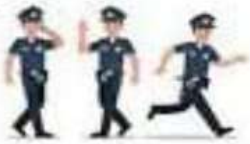

7. They _____our security guards. They will take _____of our house.

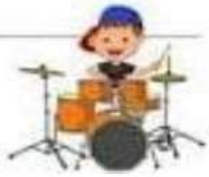

8. I _____a drummer. I _____to play drums.

Worksheet – 3

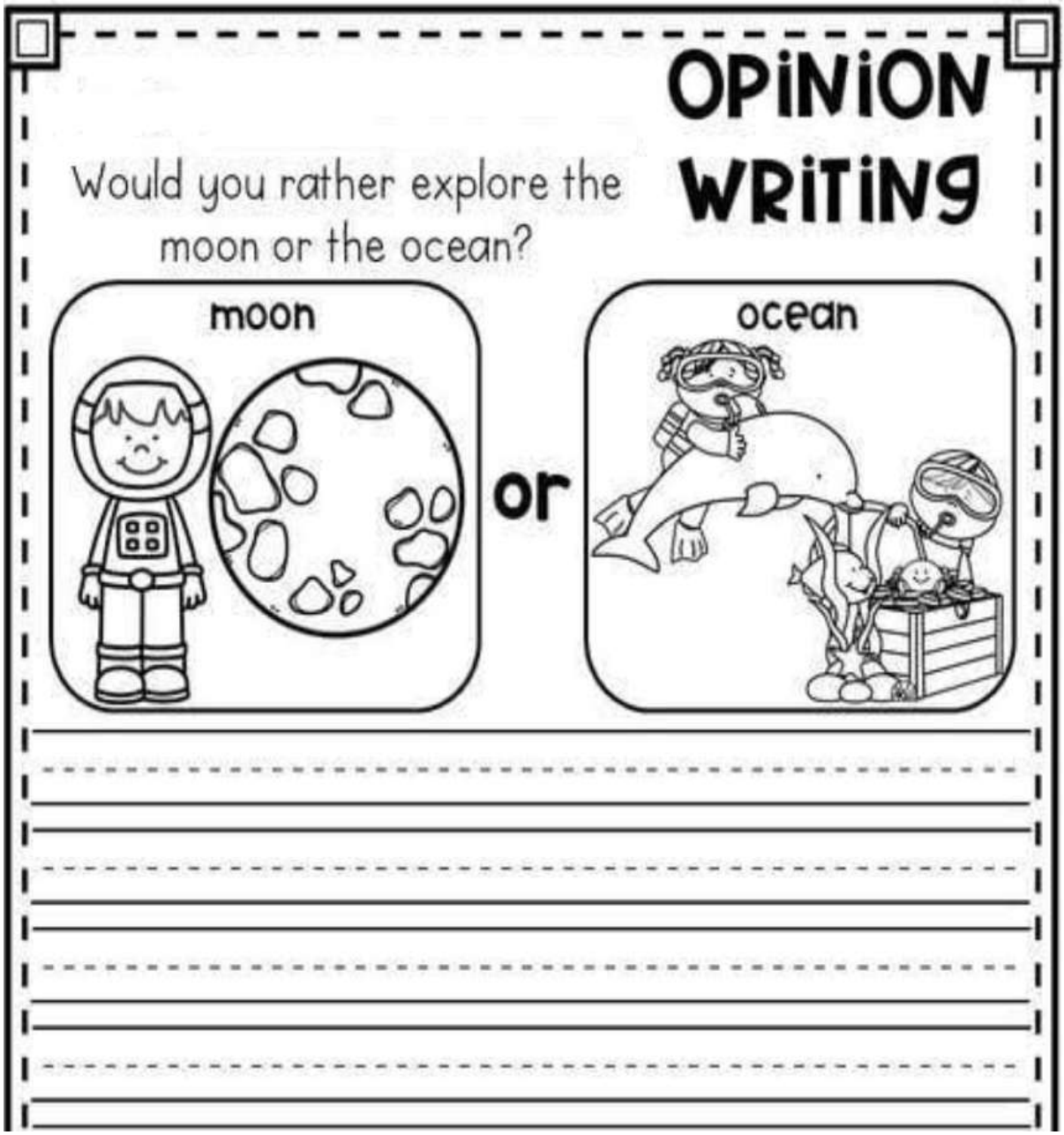

Paragraph writing

<u>Worksheet -4</u>

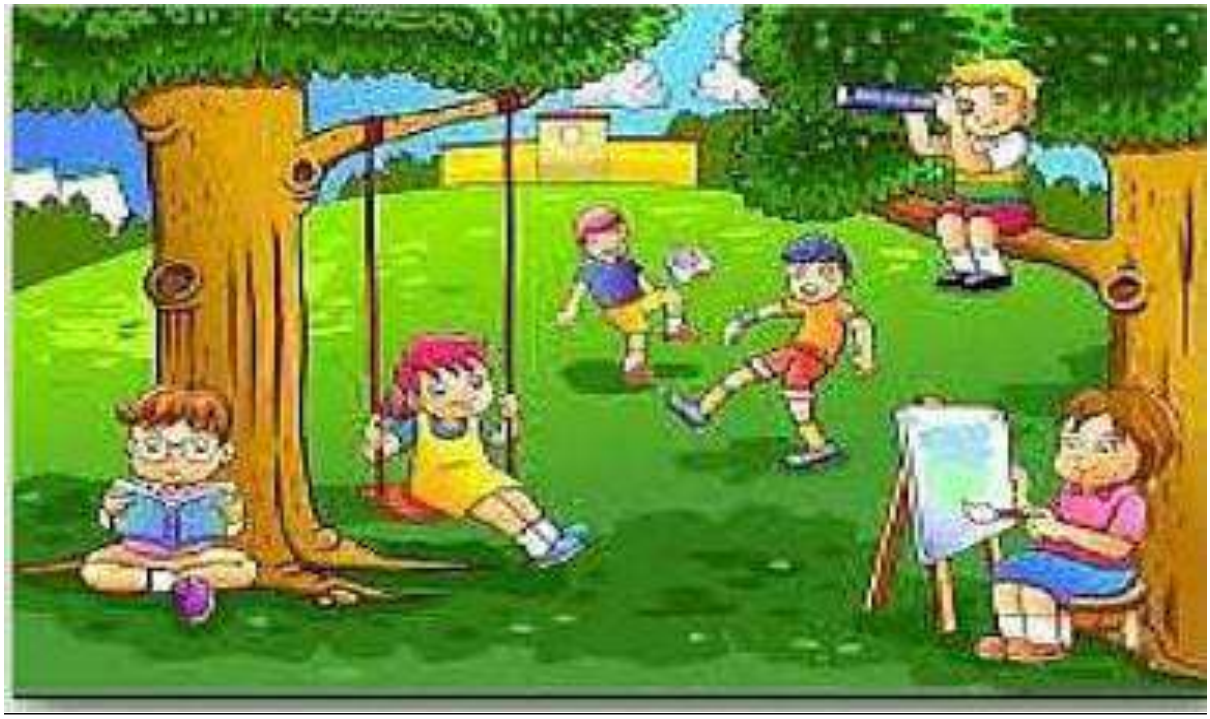

Look at the picture and write a paragraph in 50-60 words.

Worksheet – 5

1) Imagine you are Alice. Write a paragraph on what happened when you found yourself in the long, low hall.

Paste or draw the pictures related to it.

2)

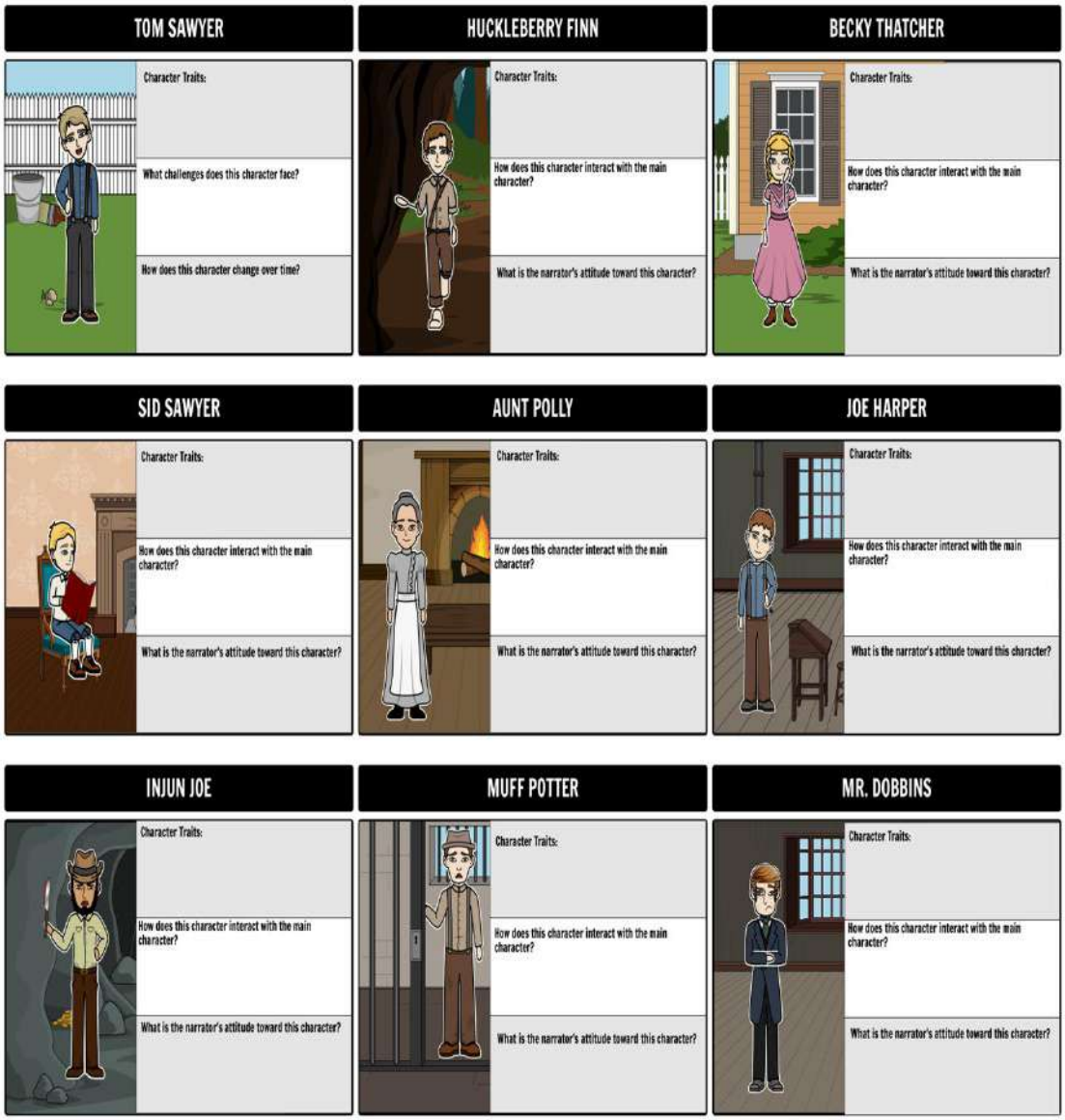

Read the story book ‘The Adventure of Tom Sawyer’ by Mark Twain and complete the activity given below.

Create your own at Storyboard That

CLASS 4

हिंदी ग्रीष्म कालीन अवकाश हेतु आवश्यक निर्देश-

गृहकार्य सुन्दरअक्षरोंमेंकरनाहै।

लिखावट पर विशेष ध्यान रहे।

Hindi worksheet 1

१.

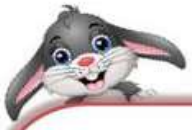

नीचे दिए गए संज्ञा शब्दों को पढ़िए तथा उसे खींचकर सही जगह पर रखिए।

Read the nouns and darg and drop them in the correct place.

पुस्तक वगीचा नेहा दिल्ली

गरमी झूला

लड़का कवूतर मिठास

सचिन तेंदुलकर केला

शेर कछुआ

दादा जी तालाव भारत

मिठास मछली पंखा वचपन

व्यक्ति	वस्तु	स्थान	पशु – पक्षी	भाव

WORKSHEET 2

शुद्ध वाक्य बनाइये

नीचे दिए गए शब्दों सही क्रम में रखकर शुद्ध वाक्य बनाइए।
Make correct sentences by placing the words given below in the correct order.

१. स्कूल / की / सोमवार / है / छुट्टी / को

---

२. कल / की / दीदी / है / शादी / मोनू / की

---

३ . बच्चें / में / खेल / है / बगीचे / रहें / बहुत / सारे

---

४ . स्कूल / में / बड़ा / है / खेल / एक / का / मैदान

---

५. है / घर / की / दिवाली / में / सफाई / जाती

Worksheet 3

वाक्य विचार

निम्नलिखित वाक्यों में उद्देश्य और विधेय बताओ -

1.कोमल अपना काम स्वयं करती है।

2.मेघ शीतल जल देता है।

3.अर्पित सबकी मदद करता है।

4.चाची जी ने भोजन बनाया।

5.भारत में सब एक समान हैं।

Worksheet 4

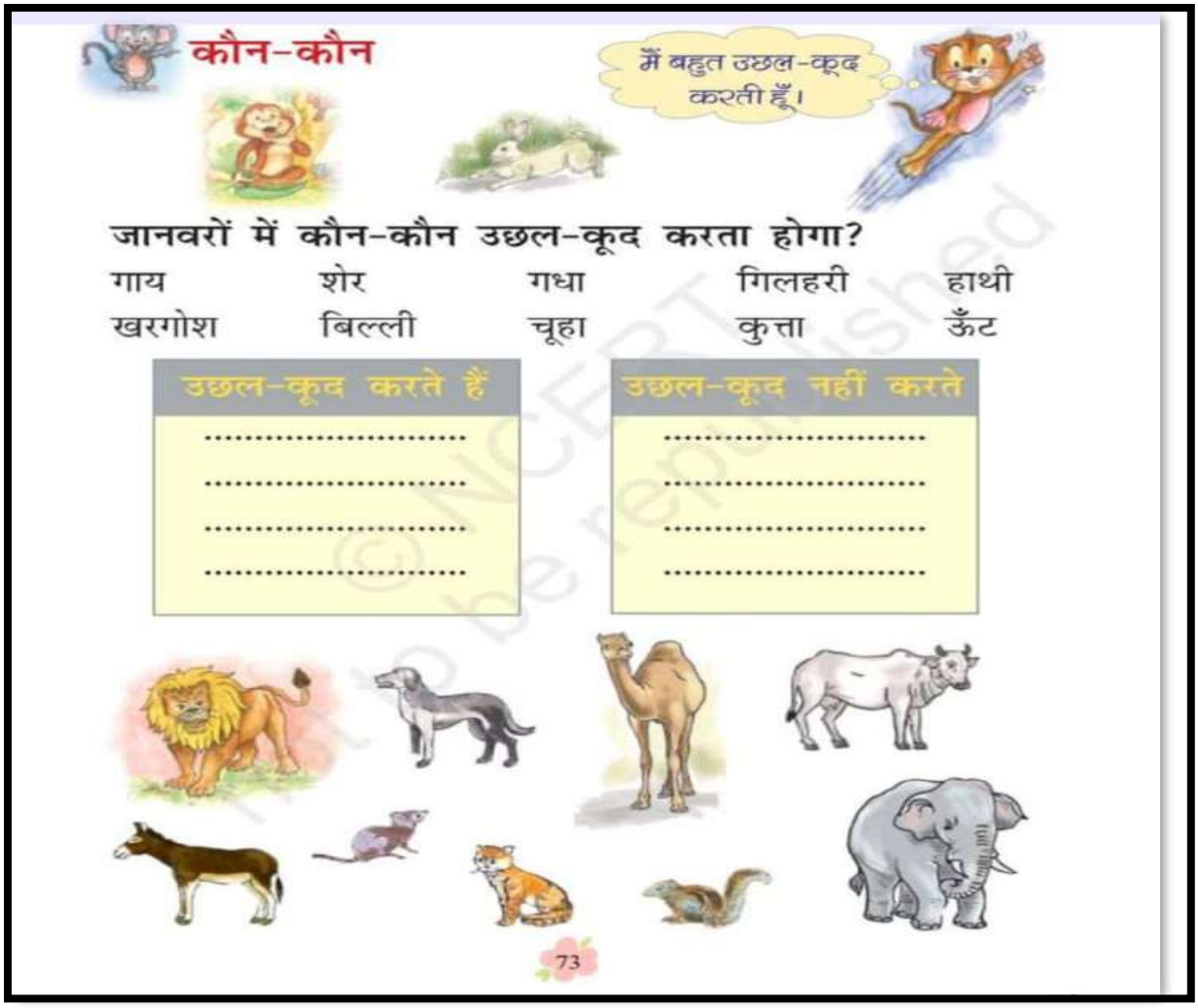

रोचक जानकारी : खेल खेल में सीखें-

कौन-कौन

मैं बहुत उछल-कूद करती हूँ।

जानवरों में कौन-कौन उछल-कूद करता होगा?

गाय	शेर	गधा	गिलहरी	हाथी
खरगोश	बिल्ली	चूहा	कुत्ता	ऊँट

उछल-कूद करते हैं	उछल-कूद नहीं करते
.....	.....
.....	.....
.....	.....
.....	.....

© NCERT not to be republished

Note: कॉपी में कराया गया सभी कार्य याद करेंगे।

Project work : (SUBJECT INRICHMENT –I)

कल्पना चावला के बारे में जानकारी इकट्ठी करके लिखो और चित्र चिपकाओ।

फाइल पेपर में करना है ।

Sanskrit

(संस्कृत कार्य पत्रिका-1)

1. चित्र देखकर ऋतुओं के नाम संस्कृत में लिखिये—

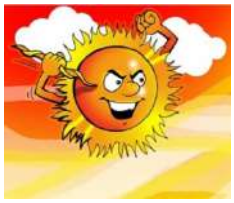

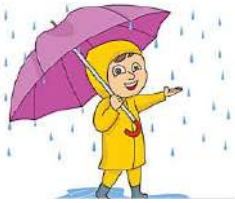

---------- ----------

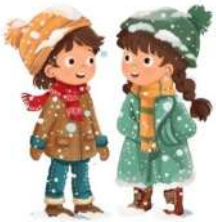

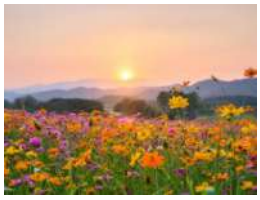

---------- ----------

2. स्वरों को क्रम से लगाइये--

उ, ऐ, अ, ओ, लृ, ई, औ, ए, आ, ऋ, ऊ, इ

----------	----------	----------	----------
----------	----------	----------	----------
----------	----------	----------	----------

कार्य पत्रिका-2

1. राष्ट्रिय प्रतीकों का चित्र बनाइये --

(क) **राष्ट्रिय पक्षी** ----------

(ख) **राष्ट्रिय पशु:** ----------

(ग) **राष्ट्रिय फलम्** ----------

(घ) **राष्ट्रिय पुष्पम्** ----------

कार्य पत्रिका-3

1. फलों के नाम संस्कृत में लिखो –

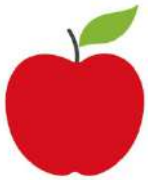

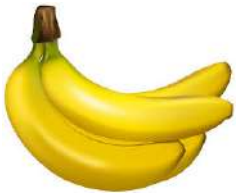

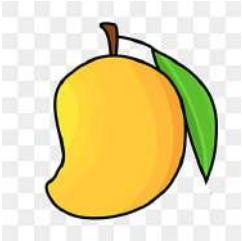

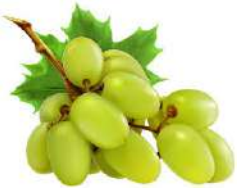

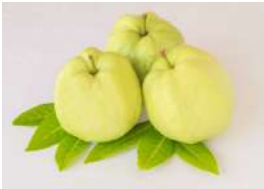

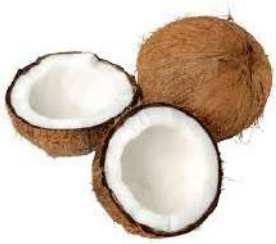

कार्य पत्रिका-4

1. सप्ताह के दिनों के नाम संस्कृत में लिखिए –

i. _____

ii. _____

iii. _____

iv. _____

v. _____

vi. _____

vii. _____

Computer

Write the full form of the following COMPUTER Terms.

RAM

_____

ROM

_____

CD

_____

DVD

_____

MB

KB

GB

TB

CPU

ALU

1. Make a list of the hardware present in the lab and categorise them as input, processing or output units.

Hardware		
Input unit	**Processing unit**	**Output unit**

2. Make a list of the software installed on the computer assigned to you and categorise them as Application software or System software.

Software	
System software	**Application software**

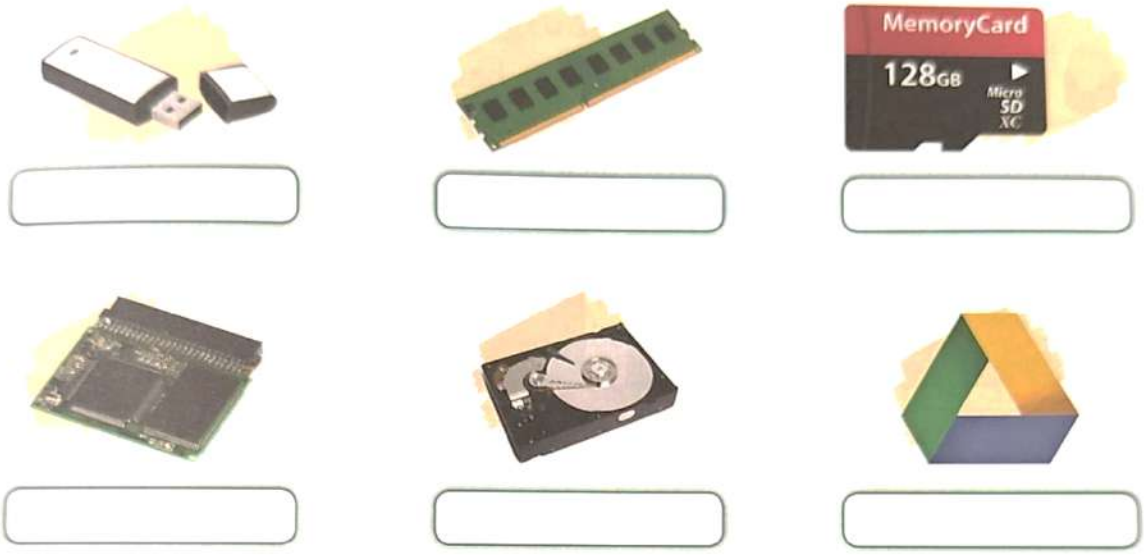

Name the following devices. Also categorise them as Primary or Secondary memory devices.

Primary memory	Secondary memory

Convert the following.

1.8 Bits = _____

2. 1024 Bytes = _____

3. 1024 KB = _____

4. 1024 MB = _____

5. 1024 GB = _____

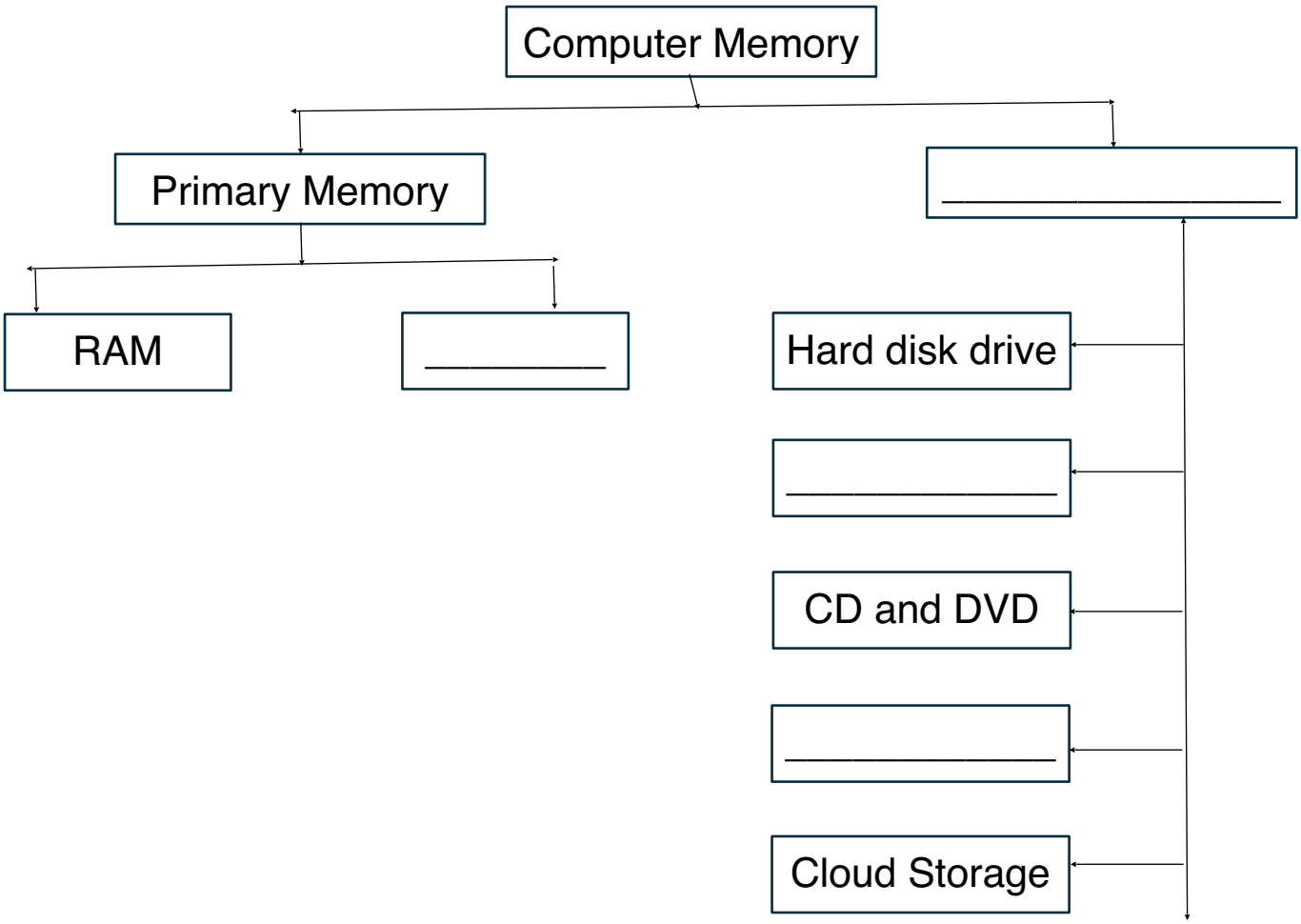

Complete the flow chart.

Maths

Worksheet -1

1.

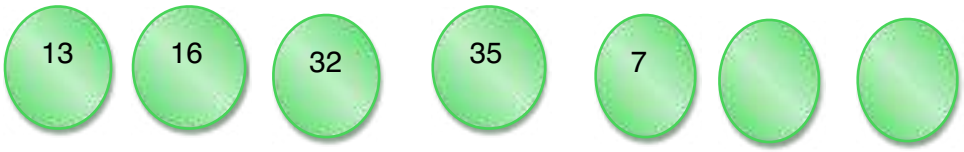

Write the next three numbers in the series

2. Find the odd one out:- 3,7,9,12,21,27._____

3. A business man planned to help the poor underprivileged section of the society.He donated 50 lakh 30 thousand to an NGO group. The group spent the whole amount in construction of flats for them . How much money did they spend? Write the answer in International System both in words and numeral. What value of the businessman is depicted here?

4. Make a robot by using different geometrical shapes.

Worksheet-2

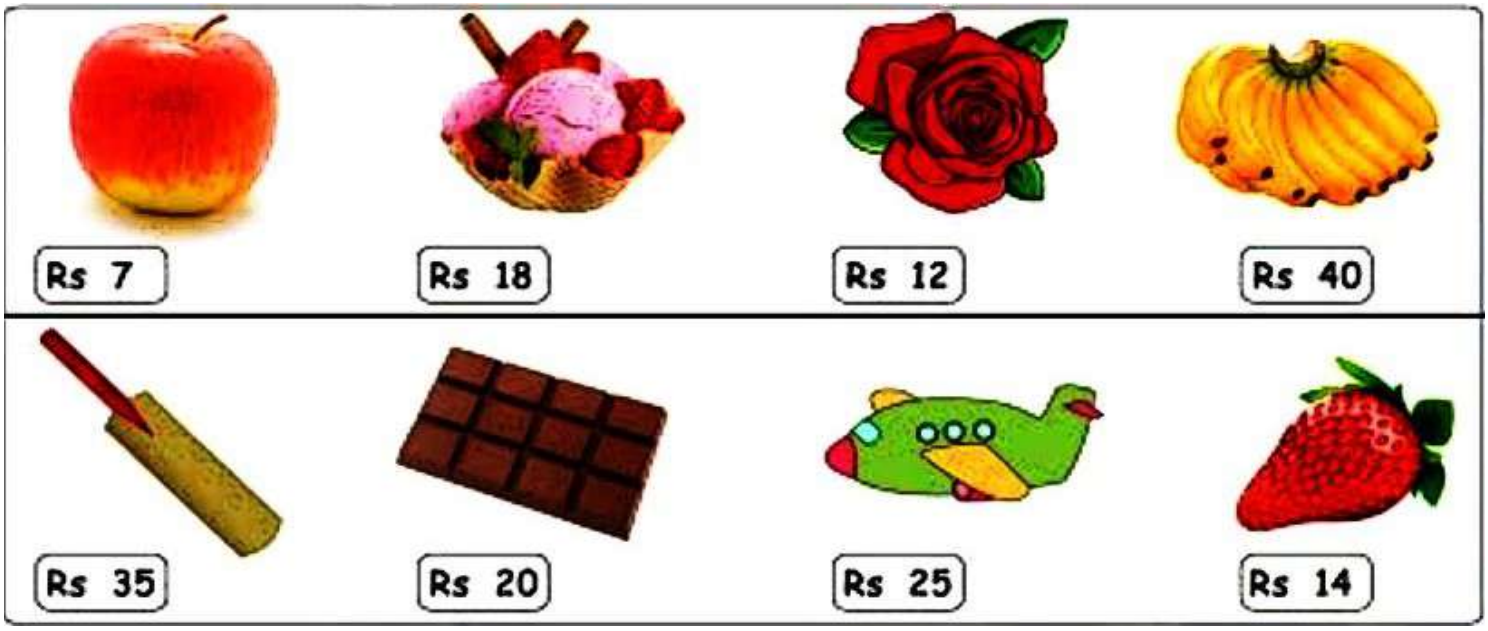

Make the Bill

Neha bought all toys from the top shelf of the toy shop and Rashi bought all the toys from the bottom shelf. Can you make a bill for them ?

Neha's bill

Items	Amount
Total	

Rashi's bill

Items	Amount
Total	

WORKSHEET -3

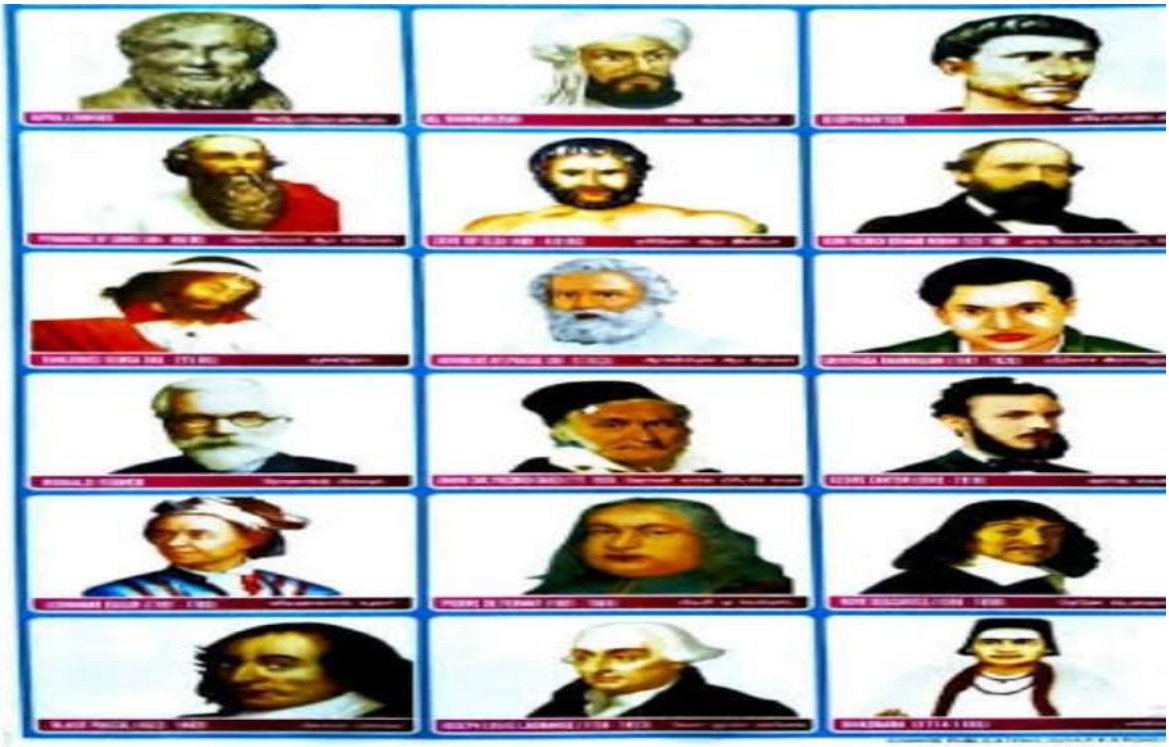

MATHEMATICS IS THE MOST BEAUTIFUL CREATION OF THE HUMAN SPIRIT

QI. Being a mathematician is hard. Only a few people have mastered this subject and achieved fame. Read about some famous Indian mathematicians. Choose any one and write in brief his/her contribution to Mathematics in around 50 words.

RESEARCH TIME

1. Take the last 5 digits of your father's/mother's mobile number.

i. Rearrange the digits to form the largest 5-digit number.
_____

ii. Rearrange the digits to form the smallest 5-digit number._____

WORKSHEET -4

Place Value Foldable

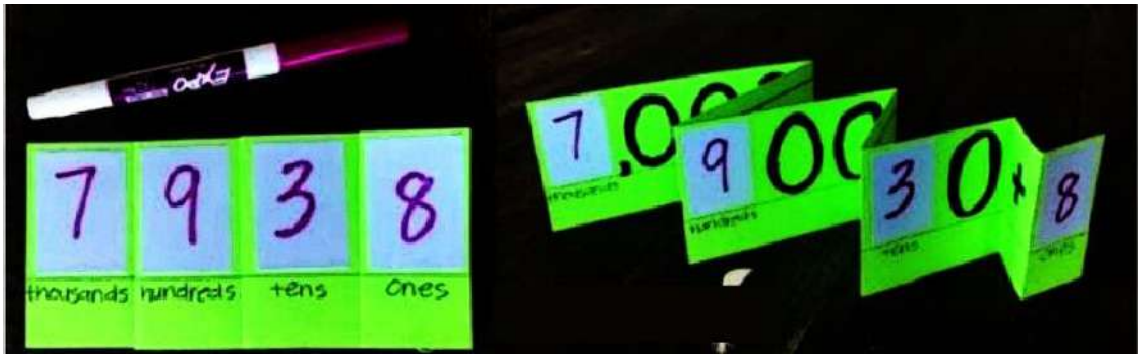

Take any four 5-digit numbers and make a place value foldable. Refer to the picture below.

PRACTICE ALL THE EXERCISES DONE IN THE CLASS

LEARN TABLES 2 TO 15

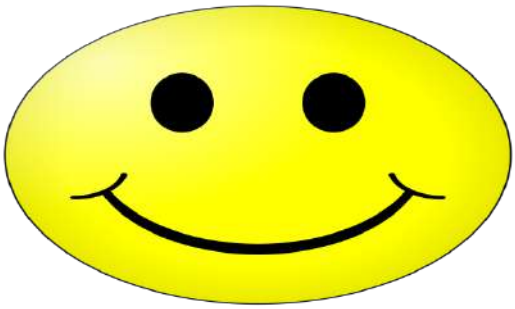

Green corner

ENVIRONMENTAL STUDIES

Worksheet-1

ECO-HERO JOURNAL

1.

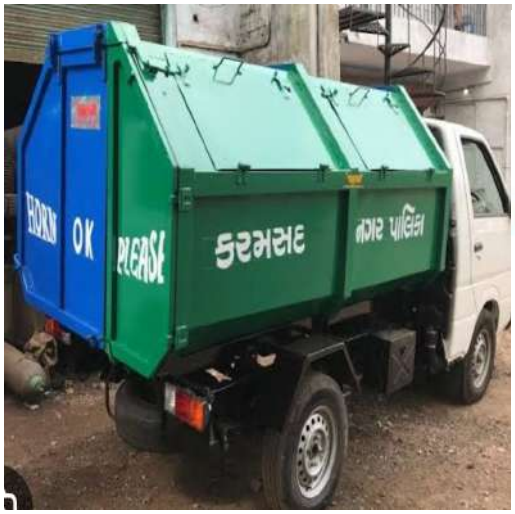

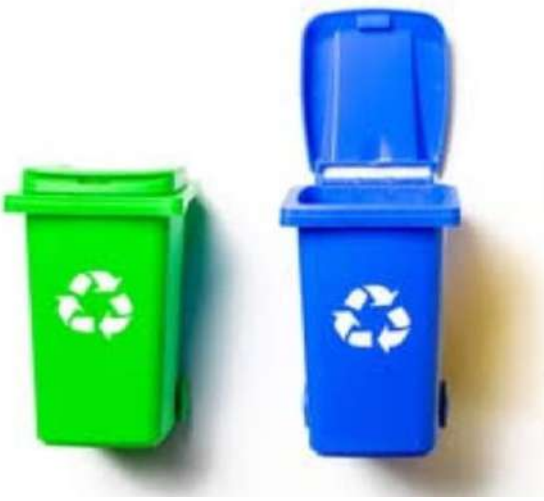

A dumping truck visits your area and goes door to door everyday .It collects the garbage and dumps it at a dumping site.

a. As responsible citizens what is your responsibility when the dump truck comes to your door?

---

b. What is the use of green and blue basket?

---

c. What is Swachh Bharat Abhiyan?

_____

ECO WARRIORS

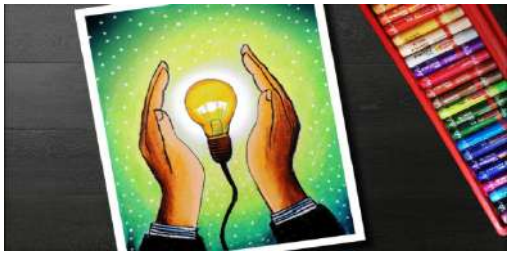

3 . During the summer break you feel hot and switch on the AC and enjoy the cool summer in your bedroom but after some time you go out to play leaving the AC and fan on .

a. Is it a good habit?

_____

b.What steps would you take to save energy ?

_____

EAT HEALTHY

BE Healthy

WORKSHEET -2

Wellness Advocate

I.

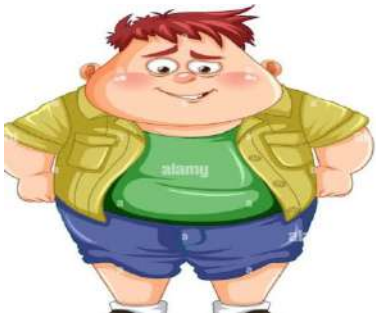

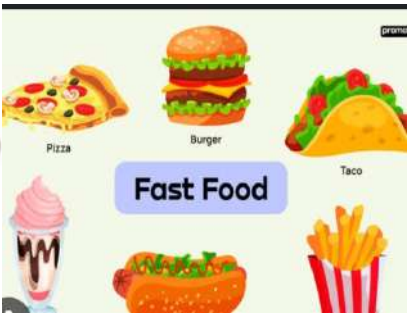

In the fast changing world our food habits have changed from taking traditional healthy diet to junk fast food.

Rakesh is loves to eat fast foods like burger , chowmein, potato chips ,chocolates ,pizza. He spends his free time playing his favourite games on his mobile. His body weight is 85 kg. He is not able to run and play around with his friend freely.

a. Is he taking the right diet?

_____

b. What is the cause of his bulky body?

_____

c. What suggestion you will give Rakesh to get rid of the condition?

_____

_____

d. Is playing game and watching reels on mobile a good habit?
_____

_____

e. How much time do you spend time on mobile phones everyday._____

WORKSHEET -3

NATURE'S NURTURER

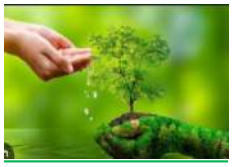

Q-1 Divide if each situation will hurt or help our Earth.

We heal our Earth by		We hurt our Earth by	
DONATE TOYS	PLANT TREES	DUMP WASTE INTO THE OCEAN	DRINK FROM REUSABLE BOTTLE
TAKE SHORTER SHOWER	PICK UP TRASH AT PARK	POUR CHEMICALS INTO THE RIVER	LEAVE THE LIGHTS ON WHEN YOU LEAVE YOUR HOUSE.

LEAVE THE WATER RUNNING WHILE WASHING CLOTHES	RECYCLE CANS AND BOTTLES	DRIVE TO THE STORE INSTEAD OF WALK	THROW TRASH OUT OF THE WINDOW

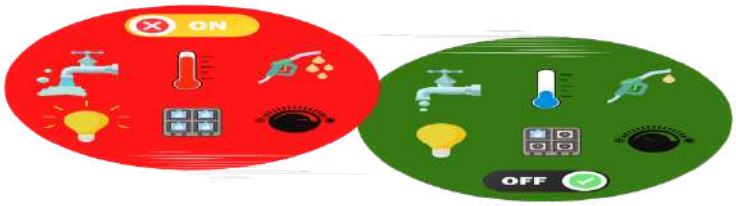

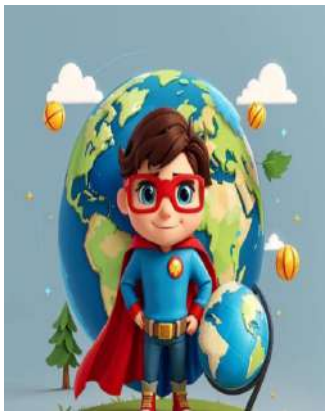

Q-2 List few things you can do to heal the planet:

Things
I Can Do To Heal The Planet EARTH

_____

_____

_____

Worksheet -4

Complete all the work done in the class and learn the question and answers of chapter 1,2,17

REASEARCH TIME

Activity:-
Put a leaf under a white sheet of paper. Hold it, hold the pencil tip sideways and rub on it. You will get an impression or the leaf

PLANT DIARY

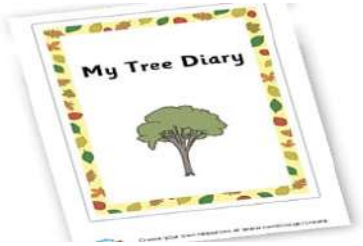

Create a planter using any old can or plastic bottles and decorate with any recycled material. Observe the growth of the plant and keep a record in a small diary made by you.